Name: _____ Date: _____

# TWO TRUTHS & ONE LIE!

**Use your math skills to determine which of the three statements below is a fib! Explain how you made your decision.**

A) 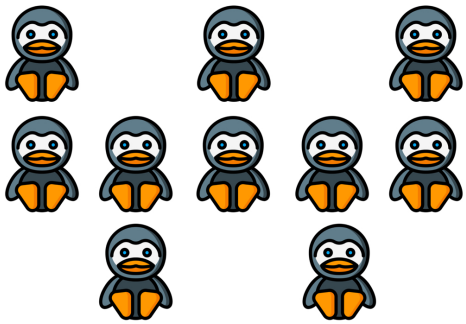 10

B) 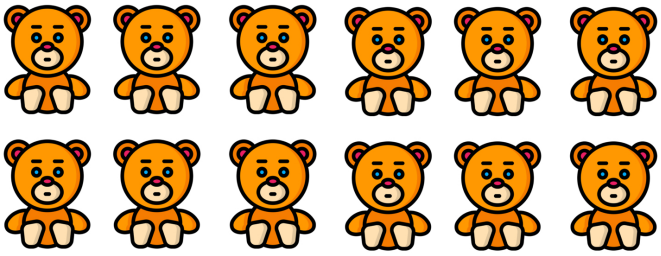 11

C) 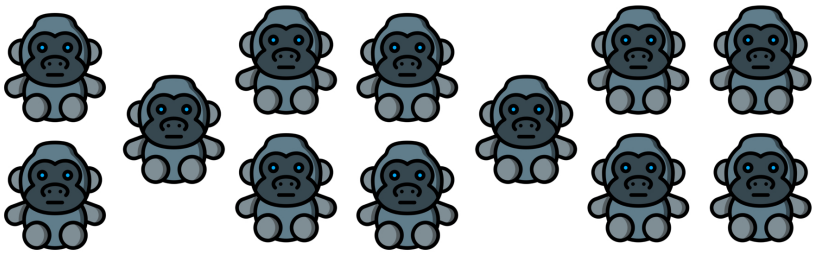 12

My Answer: _____

Mashup Math LLC | All Rights Reserved | Get more fun K-8 holiday-themed math activities at www.mashupmath.com

Key: B

Mashup Math LLC | All Rights Reserved | Get more fun K-8 holiday-themed math activities at www.mashupmath.com