Name: _____ Date: _____

mashupmath

TWO TRUTHS & ONE LIE!

Use your math skills to determine which of the three statements below is a fib! Explain how you made your decision.

INSECTS SPOTTED OUTSIDE

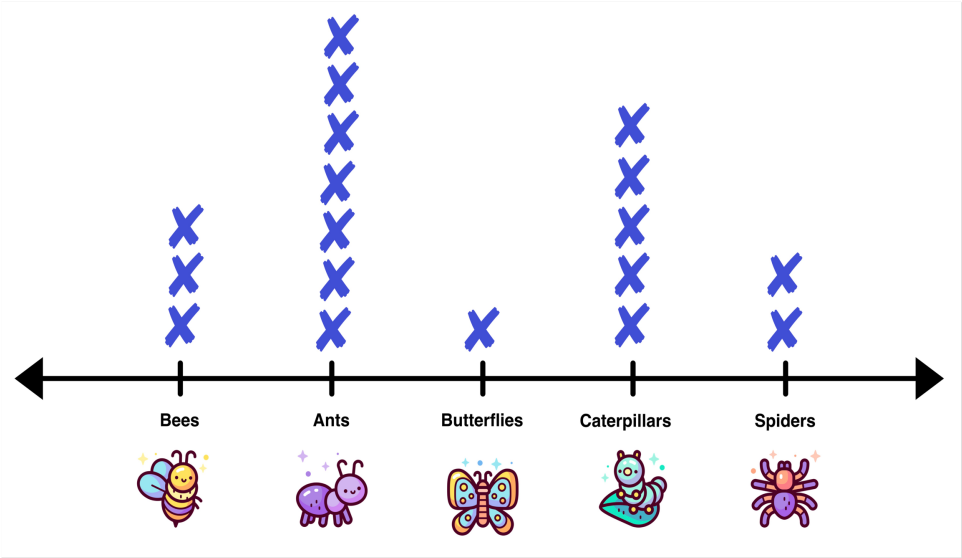

1) 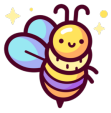 were spotted more than 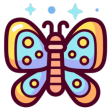 .

2) 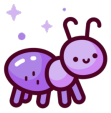 were spotted the most.

3) 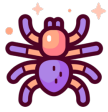 were spotted 3 more times than 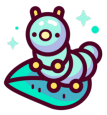 .

My Answer: _____

Mashup Math LLC | All Rights Reserved | Get more fun K-8 holiday-themed math activities at www.mashupmath.com

Key: 3

Mashup Math LLC | All Rights Reserved | Get more fun K-8 holiday-themed math activities at www.mashupmath.com