Name: _____ Date: _____

mashupmath

TWO TRUTHS & ONE LIE!

Use your math skills to determine which of the three statements below is a fib! Explain how you made your decision.

1)

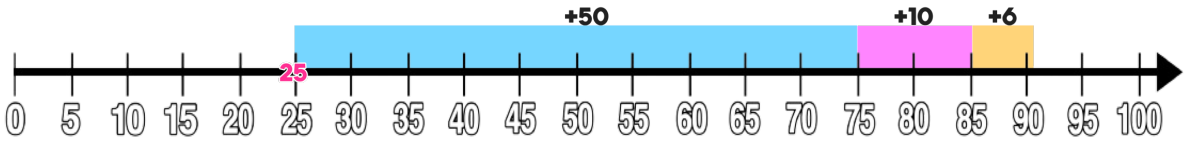

25 + 56 = 91

2)

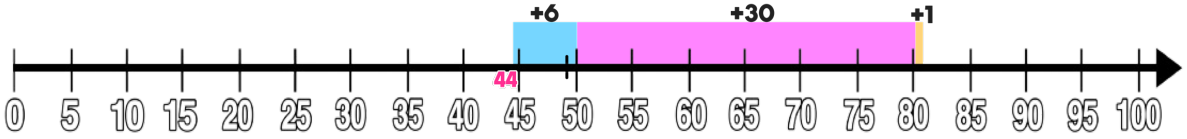

44 + 37 = 81

3)

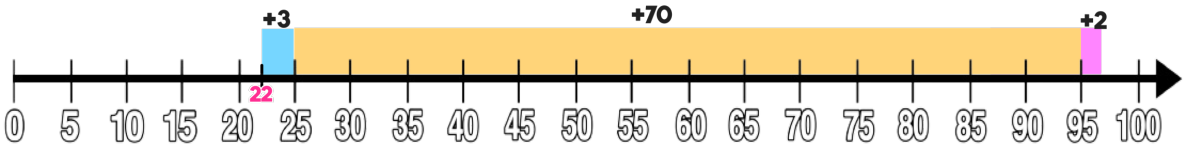

22 + 75 = 97

My Answer: _____

Mashup Math LLC | All Rights Reserved | Get more fun K-8 holiday-themed math activities at www.mashupmath.com

Key: 1 (the number line is incorrect)

Mashup Math LLC | All Rights Reserved | Get more fun K-8 holiday-themed math activities at www.mashupmath.com