Name: _____ Date: _____

mashupmath

TWO TRUTHS & ONE LIE!

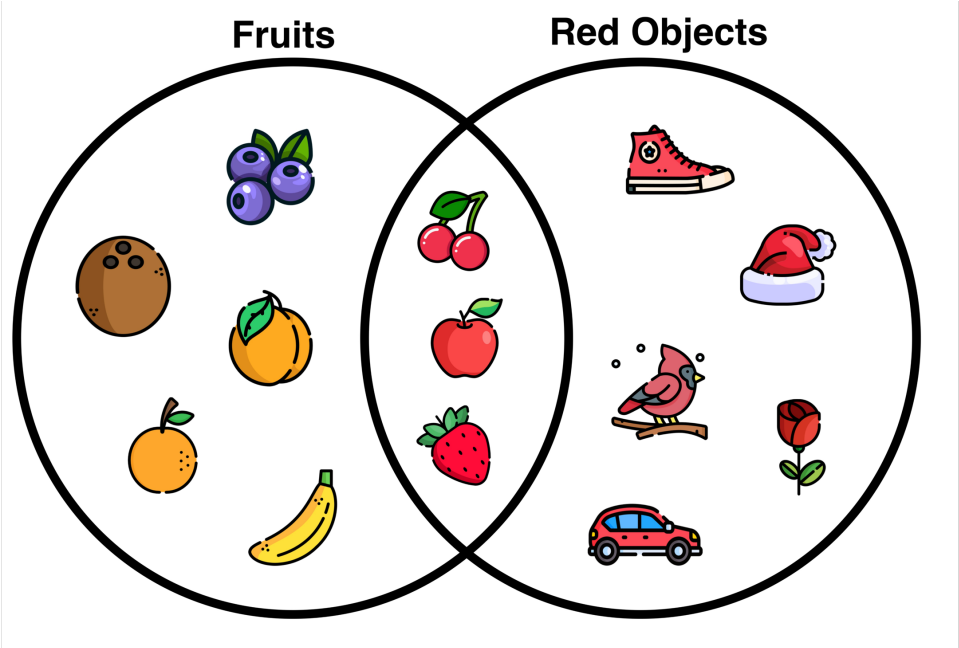

Use your math skills to determine which of the three statements below is a fib! Explain how you made your decision.

1) There are 8 total fruits in the diagram.

2) 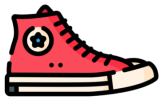 is red, but not a fruit.

3) 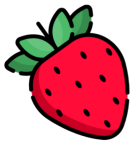 is a fruit, but not red.

My Answer: _____

Mashup Math LLC | All Rights Reserved | Get more fun K-8 holiday-themed math activities at www.mashupmath.com

Key: 3

Mashup Math LLC | All Rights Reserved | Get more fun K-8 holiday-themed math activities at www.mashupmath.com