Name: _____ Date: _____

mashupmath

TWO TRUTHS & ONE LIE!

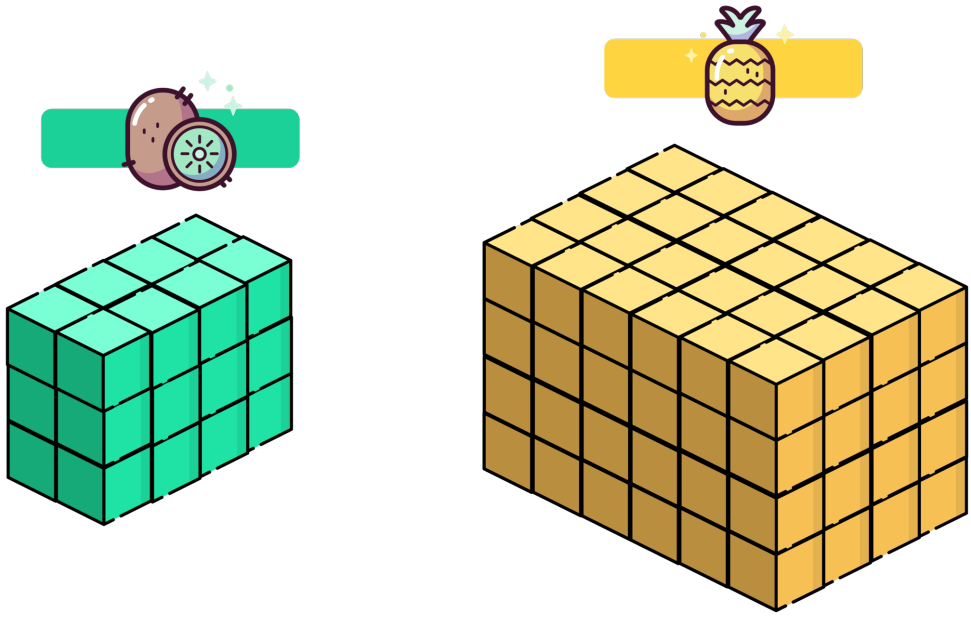

Use your math skills to determine which of the three statements below is a fib! Explain how you made your decision.

1) The volume of 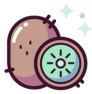 is one-quarter the the volume of 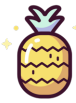 .

2) The volume of 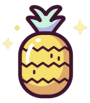 is 62 square units larger than the volume of 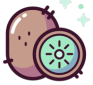 .

3) 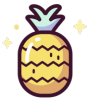 has a volume of 96 square units.

My Answer: _____

Mashup Math LLC | All Rights Reserved | Get more fun K-8 holiday-themed math activities at www.mashupmath.com

Key: 2

Mashup Math LLC | All Rights Reserved | Get more fun K-8 holiday-themed math activities at www.mashupmath.com